CONSTRUCTION
INDUSTRY COUNCIL
建造業議會

Structural Steel Erector Trade Test Mock Written Test Paper

此文件關於結構鋼架工工藝測試考題有需要索取此文件的中文版本，請致電 2100 9000 與香港建造業工藝測試中心聯絡。

Disclaimer

No part of this material may be reproduced or transmitted in any form or any means without the written permission of the CIC. Whilst reasonable efforts have been made to ensure the accuracy of the information contained in this material, the CIC nevertheless would encourage readers to seek appropriate independent advice from their professional advisers where possible and readers should not treat or rely on this material as a substitute for such professional advice for taking any relevant actions.

Enquiries

Enquiries on this Material may be made to the Hong Kong Construction Industry Trade Testing Centre at:

95, Yue Kwong Road
Aberdeen
Hong Kong

Tel: (852) 2100 9000
Fax: (852) 2100 9090
Email: enquiry@cic.hk
Website: www.cic.hk

© 2020 Construction Industry Council.

1. Which kind of illness is easy to be induced for manual workers? / Labourer would be easily infected by which kind of illness ?
   a. Anthrax
   b. Cirrhosis
   c. Streptococcus suis infection
   d. Tenosynovitis of hand or forearm

2. What should be worn when working under noisy environment?
   a. Safety goggles
   b. Ear protectors
   c. A safety harness
   d. Safety shoes

3.

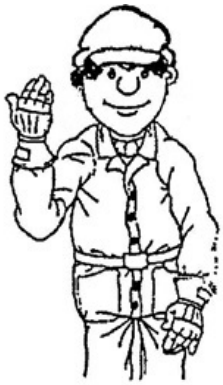

The gesture given by the person in the diagram is _____.
   a. Activate away from me
   b. Ready for activating the machinery
   c. Activate towards me
   d. Ready for turning the machinery

4. What is the usual colour of acetylene cylinder for oxyacetylene welding?
   a. Black
   b. Maroon red
   c. Green
   d. Yellow

5. What is the usual colour of oxygen cylinder for oxyacetylene welding?
   a. Black
   b. Red
   c. Blue
   d. Grey

6.

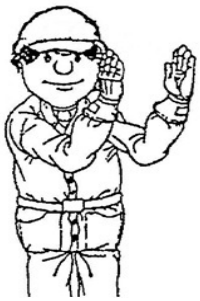

The gesture given by the person in the diagram is:
   a. Drive backwards at regular speed
   b. Drive forwards at regular speed
   c. Short-distance slow drive
   d. Two persons work at the same time

7. According to circulars of the Work Branch, in between July to September all wire ropes and lifting equipment must be coloured _____ for classifcation?
   a. Green
   b. Orange
   c. Yellow
   d. Blue

8. If the lifting gear is painted with red colour, what does it indicate?
   a. For any
   b. Pending for inspection
   c. For maintenance
   d. Scrapping

9. If the lifting gear is painted with white colour, what does it indicate?
   a. For any
   b. Scrapping
   c. For maintenance
   d. Pending for inspection

10. After temporary installation of steel structure, which of the following equipment should be used for securing?
   a. Adjustable bracing
   b. Manual hoist
   c. Adjustable spanner
   d. Ratchet wrench

11. When lifting the steel for mounting, what must the steel be equipped with to prevent damages to the surface of the steel?
    a. Stainless steel plate
    b. Cleaning rags
    c. Plastic pads
    d. Corrugated fiberboard

12. In order to enhance the stability when lifting weights, what should be attached to the weights?
    a. Wire rope
    b. Wire
    c. Long rope
    d. Hose

13. Where on the shackle should the buckle of the wire be attached to?
    a. U-shaped shackle body
    b. Anywhere
    c. None of the above
    d. The bolt

14. When installing beams, all bolts shall be equipped and tightened by pulling _____.
    a. Clockwise
    b. Away from the centre
    c. Anti-clockwise
    d. In any convenient way

15. In violation of section 9 of the Prevention of Bribery Ordinance, the maximum penalty is:
    a. Imprisonment for 10 years
    b. A fine of $10,000 and imprisonment for 1 year
    c. A fine of $500,000 and imprisonment for 7 years
    d. Imprisonment for 20 years

16. Which of the item is not a common corruption trap in the construction industry?
    a. Clerks of works
    b. Letting of works
    c. Indiscriminate use of valuable data
    d. Voluntary services

17. The expiry date of Certificate of Test and Thorough Examinations of Lifting Appliance (Form 4/5) is _____.
    a. 1 month
    b. 12 months
    c. 6 months
    d. 3 months

18. According to the ordinance, which of the following cards should a worker possess when entering the construction site?
    a. A valid “green card”
    b. Home return permit
    c. Member card of the union
    d. Medical card

19. For newly purchased lifting equipment, what kind of form from Labour Department must be issued by qualified persons?
    a. Form five
    b. Form seven
    c. Form four
    d. Form six

20. Where the bolt is tightened at the specified extent of pulling force using torque wrench, what kind of sound would it create?
    a. A bang
    b. A "ticking" sound
    c. A squeak
    d. None of the above

- End of Paper -